Telling the Time

Write down the time each clock is showing on the line underneath.

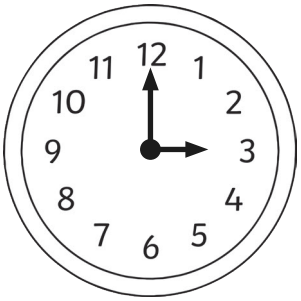

_____

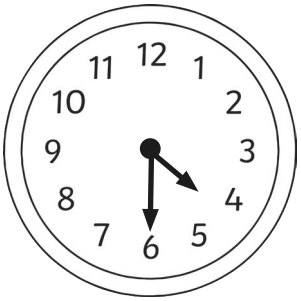

_____

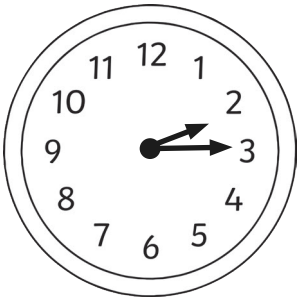

_____

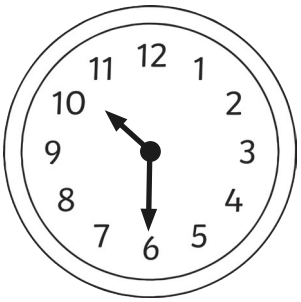

_____

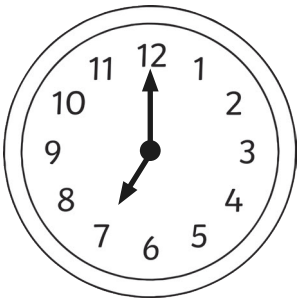

_____

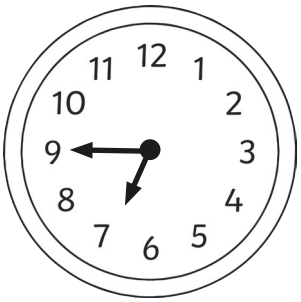

_____

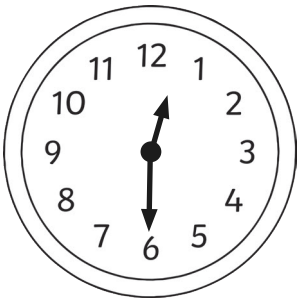

_____

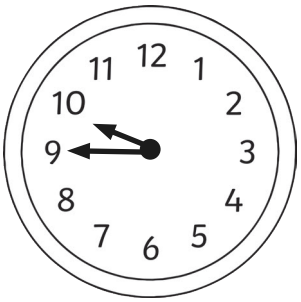

_____

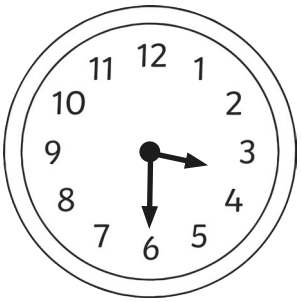

_____

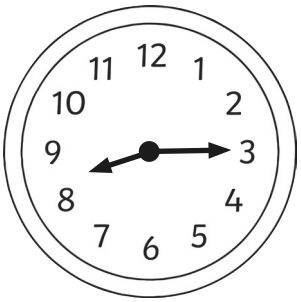

_____

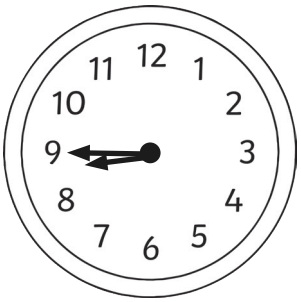

_____

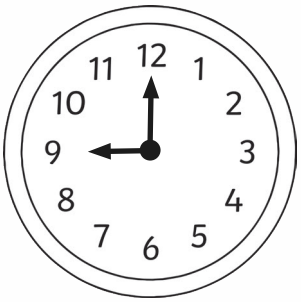

_____

Telling the Time **Answers**

Write down the time each clock is showing on the line underneath.

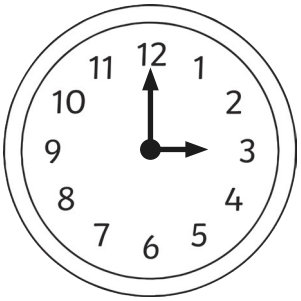 3 o'clock	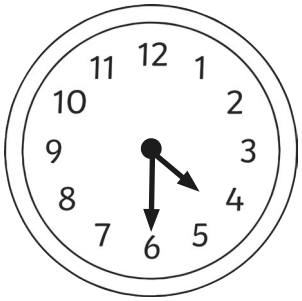 half past 4	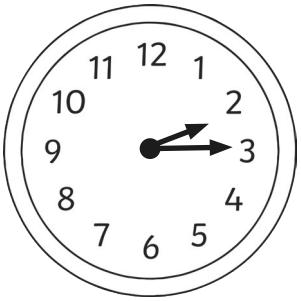 quarter past 2
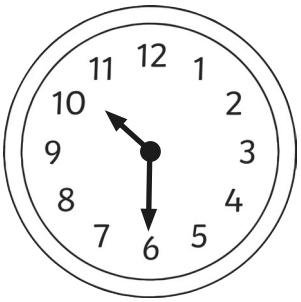 half past 10	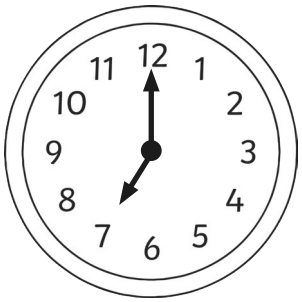 7 o'clock	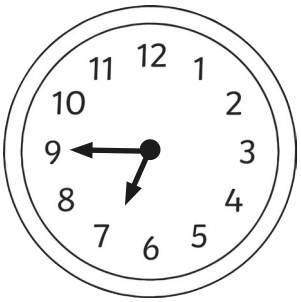 quarter to 7
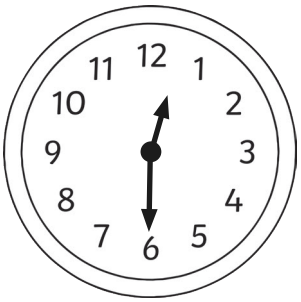 half past 12	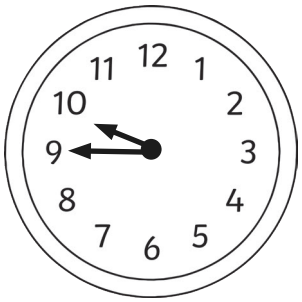 quarter to 10	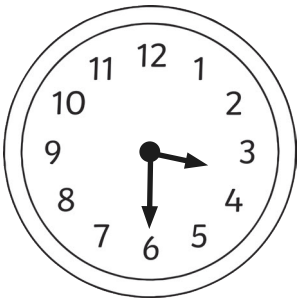 half past 3
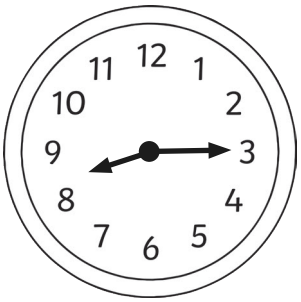 quarter past 8	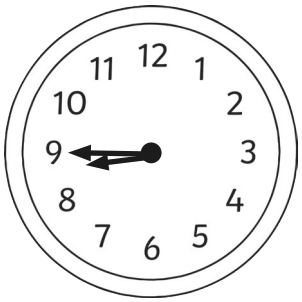 quarter to 9	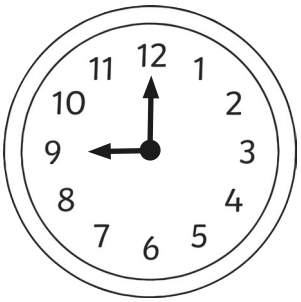 9 o'clock